


ESCOLA: _____



NOME: _____

PROFESSOR: _____ DATA: ____/____/____



PASSATEMPO

1 - ESSE É O QUARTO DO CASCUDO. ENCONTRE 7 DIFERENÇAS ENTRE AS CENAS.



Q
QUARTO